virtual mathsweek LONDON
22–26 JUNE 2020

@MathsWeekLDN

#MathsWeekLDN

London symbols challenge!

LEO ACADEMY TRUST
LEARNING. EXCELLENCE. OPPORTUNITY

@LEO_Maths

#
LEODistanceLearning

Level 1

- Each symbol is a different whole number each time

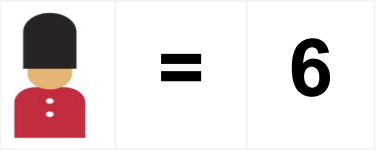

… or maybe ...

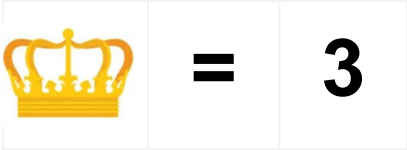

- Work out the first symbol is worth

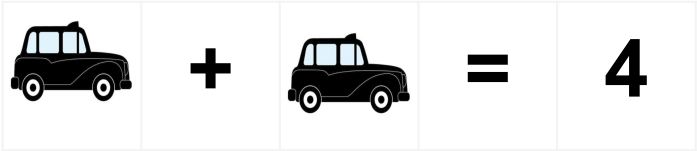

2 + 2 = 4

… so ...

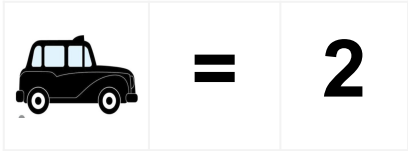

- Use this knowledge to work out the other symbol!

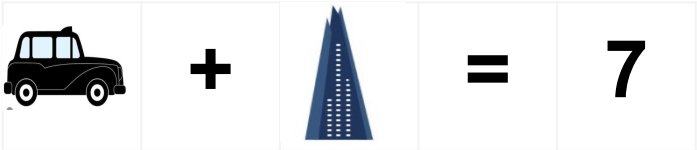

2 + ? = 7

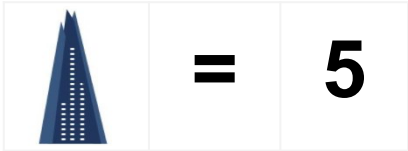

… so ...

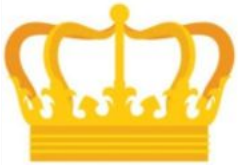	+	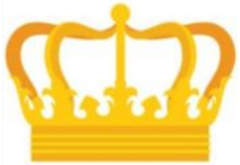	=	2
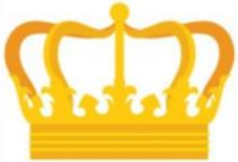	+	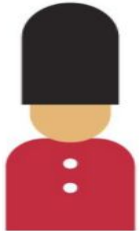	=	3

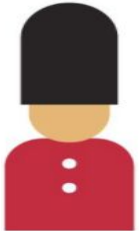	=	?

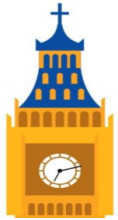	+	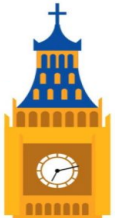	=	6
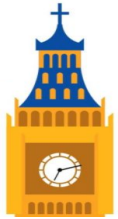	+	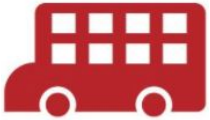	=	7

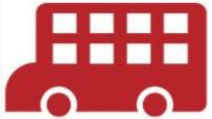	=	?

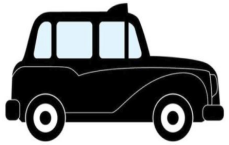	+	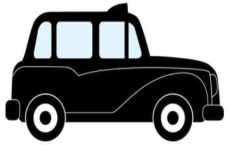	=	10
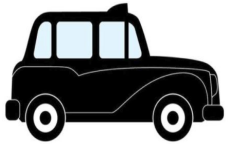	+	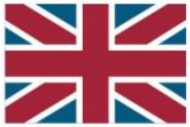	=	6

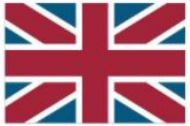	=	?

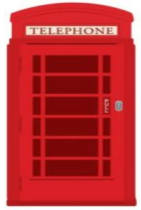	+	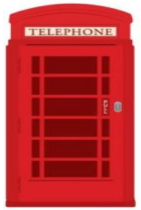	=	4
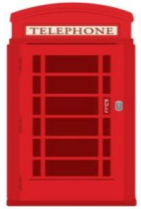	+	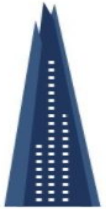	=	5

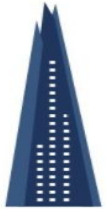	=	?

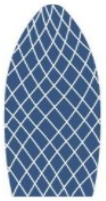	+	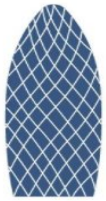	=	8
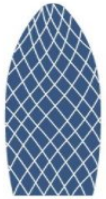	+	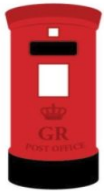	=	6

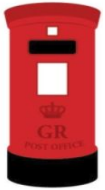	=	?